38 ACTIVIDADES

¿QUÉ VAMOS A TRABAJAR?

- NUMERACIÓN.
- NÚMEROS HASTA EL 30.
- MAYOR/MENOR/ IGUAL.
- SERIES.
- ANTERIOR/POSTERIOR.
- CANTIDAD.
- 8 PLANTILLAS PARA ADAPTAR ACTIVIDADES.

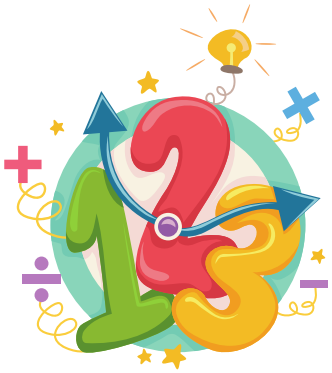

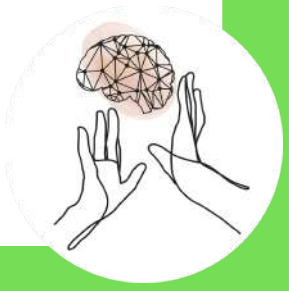

Autor pictogramas: Sergio Palao Procedencia: http://catedu.es/arasaac/ Licencia: CC (BY -NC) Autora: Mª Jesús Fernández. @a_traves_de_mis_sentidos. Canva Educación

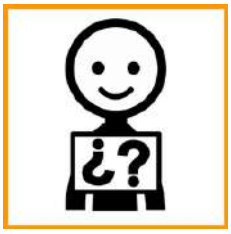

NOMBRE

Números (hasta el 10)

1	UNO DOS	6	SIETE SEIS
2	TRES DOS	7	UNO SIETE
3	TRES CINCO	8	CINCO EIGHT
4	CUATRO NUEVE	9	NUEVE DIEZ
5	DIEZ CINCO	10	UNO DIEZ

Autor pictogramas: Sergio Palao Procedencia: http://catedu.es/arasaac/ Licencia: CC (BY -NC) Autora: Mª Jesús Fernández. @a_traves_de_mis_sentidos. Canva Educación

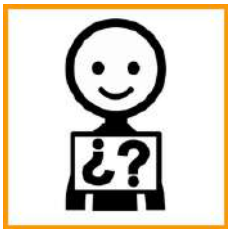

NOMBRE

Números (hasta el 20)

11	ONCE DOS	16	SIETE DIECISÉIS
12	TRES DOCE	17	DIECISIETE SIETE
18	TRES DIECIOCHO	13	VEINTE TRECE
14	CATORCE NUEVE	19	DIECINUEVE DIEZ
15	DIEZ QUINCE	20	VEINTE DIEZ

Autor pictogramas: Sergio Palao Procedencia: http://catedu.es/arasaac/ Licencia: CC (BY -NC) Autora: Mª Jesús Fernández. @a_traves_de_mis_sentidos. Canva Educación

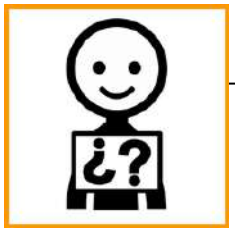

NOMBRE

Números (hasta el 10)

CUATRO	DOCE	UNO	NUEVE
TRES	OCHO	SEIS	CINCO
SIETE	ONCE	DOS	DIEZ

1	2	3
4	5	6
7	8	9
10		

Autor pictogramas: Sergio Palao Procedencia: http://catedu.es/arasaac/ Licencia: CC (BY -NC) Autora: Mª Jesús Fernández. @a_traves_de_mis_sentidos. Canva Educación

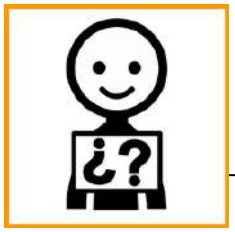

NOMBRE

Números (hasta el 20)

ONCE	DOCE	DIECISITE	CATORCE
QUINCE	VEINTE	TRECE	TWENTY-FOUR
THIRTEEN	DIECISÉIS	DIECIOCHO	DIECINUEVE

11	12	13
14	15	16
17	18	19
20		

Autor pictogramas: Sergio Palao Procedencia: http://catedu.es/arasaac/ Licencia: CC (BY -NC) Autora: Mª Jesús Fernández. @a_traves_de_mis_sentidos. Canva Educación

MAYOR - MENOR

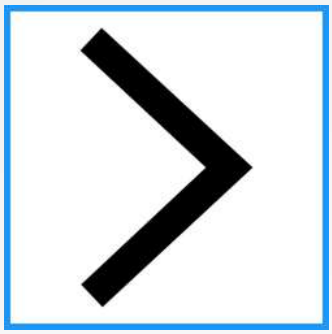

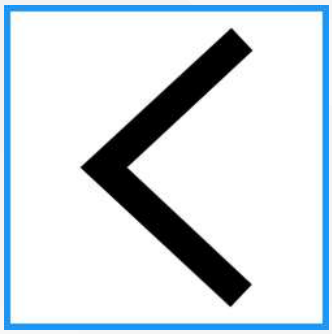

Hasta el 10

3 ◯ 5	7 ◯ 8	1 ◯ 9
2 ◯ 1	4 ◯ 6	7 ◯ 8
5 ◯ 6	3 ◯ 7	2 ◯ 3
4 ◯ 2	5 ◯ 1	9 ◯ 2
5 ◯ 3	2 ◯ 4	6 ◯ 3

Autor pictogramas: Sergio Palao Procedencia: http://catedu.es/arasaac/ Licencia: CC (BY -NC) Autora: Mª Jesús Fernández. @a_traves_de_mis_sentidos. Canva Educación

MAYOR	IGUAL	MENOR
>	=	<

Hasta el 20

10 ◯ 20

19 ◯ 19

15 ◯ 18

17 ◯ 11

8 ◯ 12

10 ◯ 10

20 ◯ 20

4 ◯ 9

18 ◯ 6

12 ◯ 18

Autora: Mª Jesús Fernández. @a_traves_de_mis_sentidos. Canva Educación

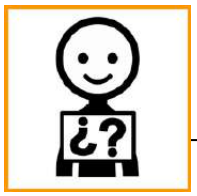

NOMBRE

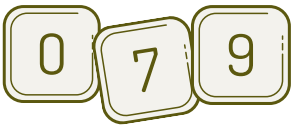

MAYOR/MENOR (hasta el 10)

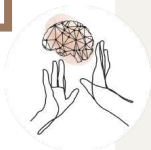

1		2
2		3
7		8
8		5
3		5

4		2
5		6
10		9
1		10
7		2

Autor pictogramas: Sergio Palao Procedencia: http://catedu.es/arasaac/ Licencia: CC (BY -NC) Autora: Mª Jesús Fernández. @a_traves_de_mis_sentidos. Canva Educación

MAYOR	IGUAL	MENOR
> 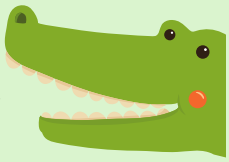	=	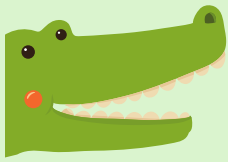 <

<, > o =

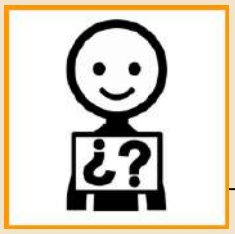

10 ◯ 8	1 ◯ 10
6 ◯ 7	3 ◯ 3
5 ◯ 5	0 ◯ 8
3 ◯ 9	7 ◯ 9
4 ◯ 2	6 ◯ 4

Autora: Mª Jesús Fernández. @a_traves_de_mis_sentidos. Canva Educación

NOMBRE

ANTERIOR/POSTERIOR

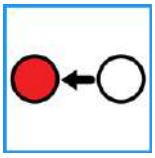

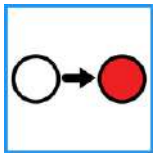

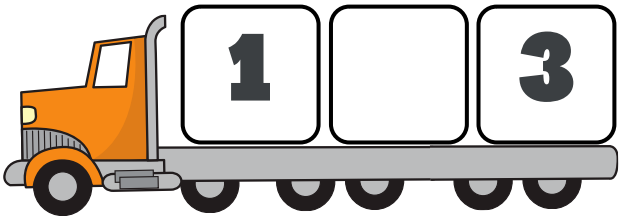

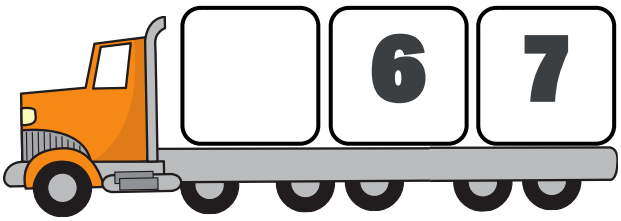

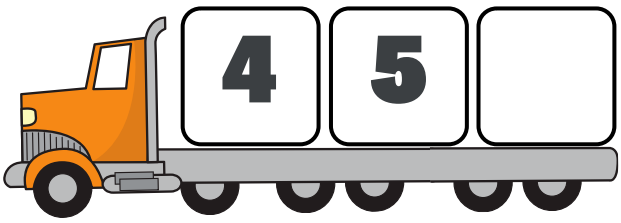

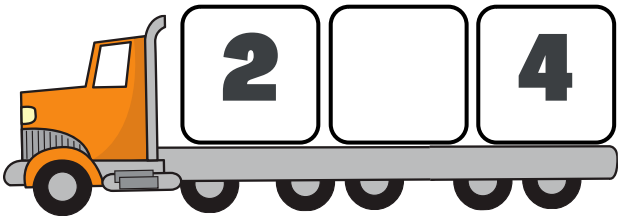

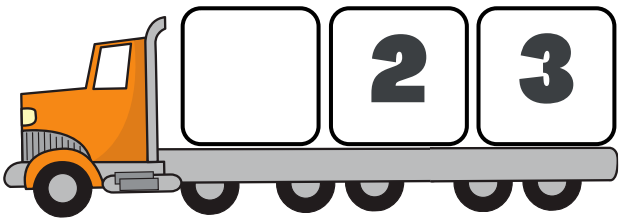

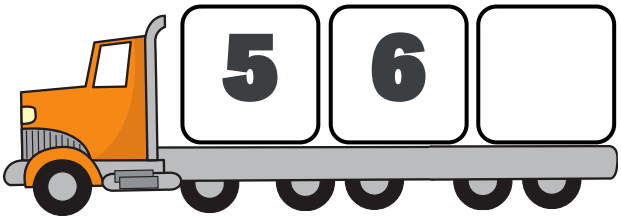

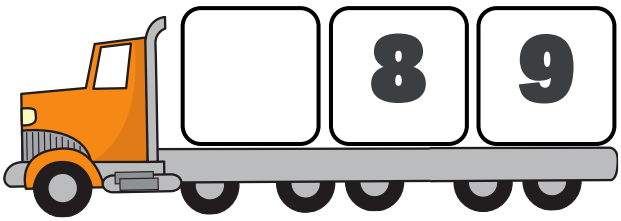

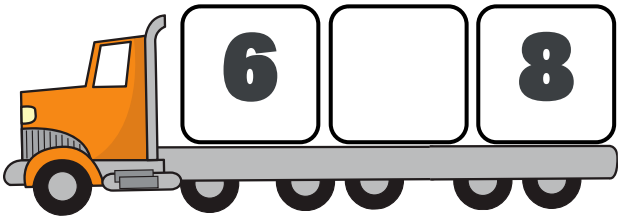

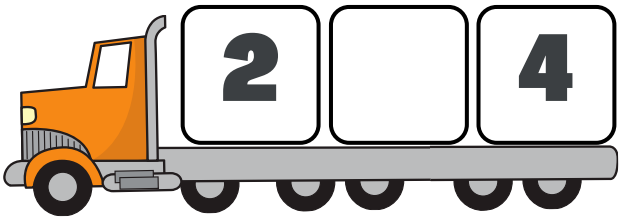

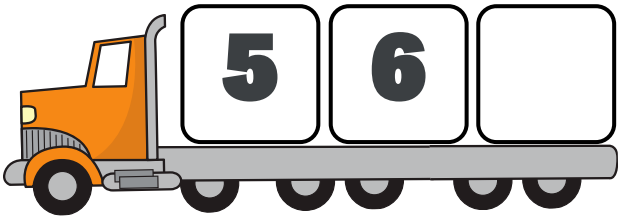

Autor pictogramas: Sergio Palao Procedencia: http://catedu.es/arasaac/ Licencia: CC (BY -NC) Autora: Mª Jesús Fernández. @a_traves_de_mis_sentidos. Canva Educación

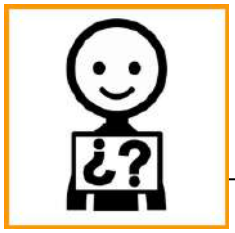

NOMBRE

Anterior/Posterior

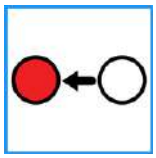

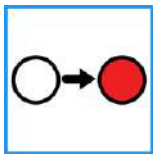

8	9	10		7	
	6			11	
	3			3	
	5			5	
	12			4	
	18			2	

Autor pictogramas: Sergio Palao Procedencia: http://catedu.es/arasaac/ Licencia: CC (BY -NC) Autora: Mª Jesús Fernández. @a_traves_de_mis_sentidos. Canva Educación

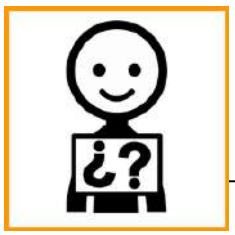

NOMBRE

Anterior/Posterior

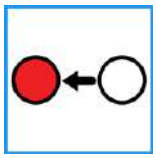

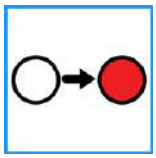

19 ←	21
←	18
←	7
←	9
←	13
←	2
←	14
←	11
←	16

16 →	18
18 →	
17 →	
12 →	
15 →	
11 →	
2 →	
19 →	
13 →	

Autor pictogramas: Sergio Palao Procedencia: http://catedu.es/arasaac/ Licencia: CC (BY -NC) Autora: Mª Jesús Fernández. @a_traves_de_mis_sentidos. Canva Educación

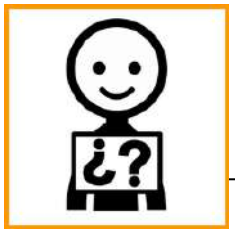

NOMBRE

Anterior/Posterior

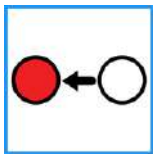

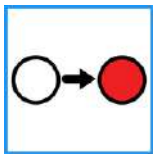

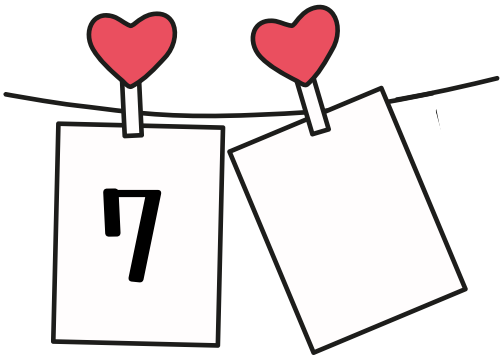

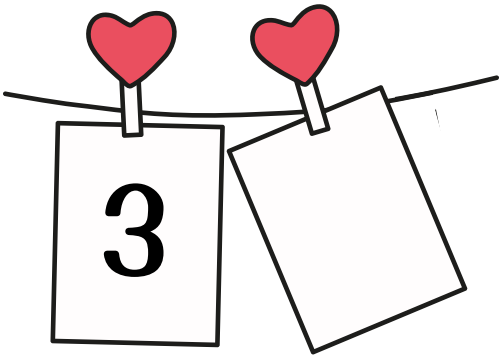

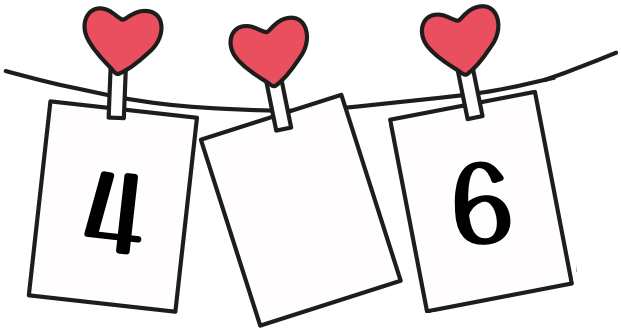

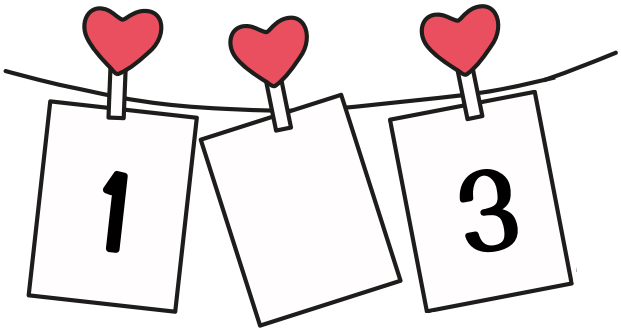

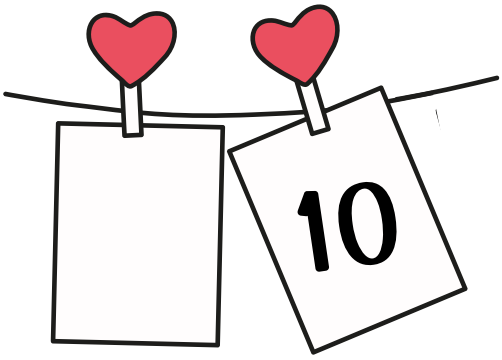

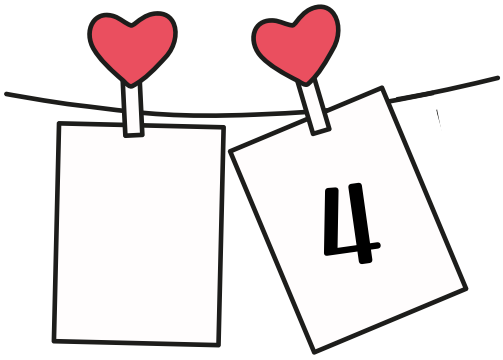

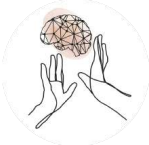

Autor pictogramas: Sergio Palao Procedencia: http://catedu.es/arasaac/ Licencia: CC (BY -NC) Autora: Mª Jesús Fernández. @a_traves_de_mis_sentidos. Canva Educación

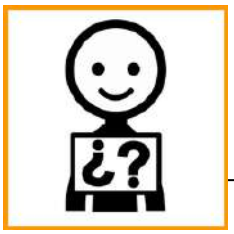

NOMBRE

Anterior/Posterior

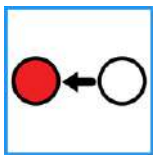

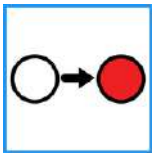

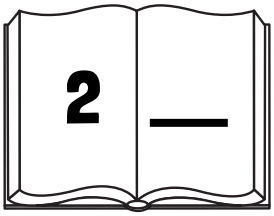

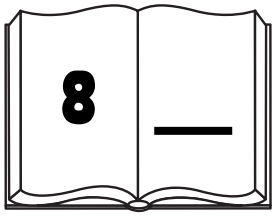

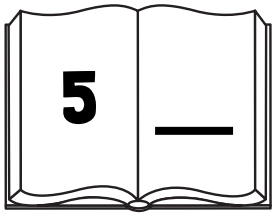

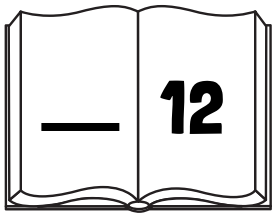

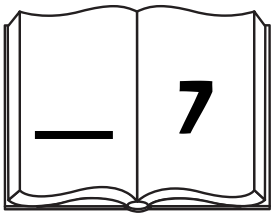

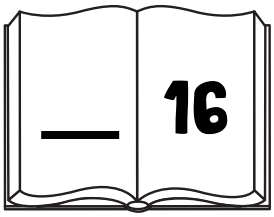

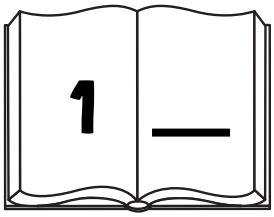

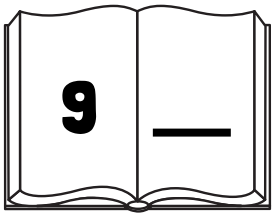

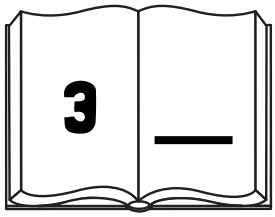

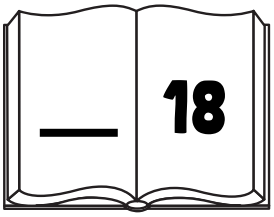

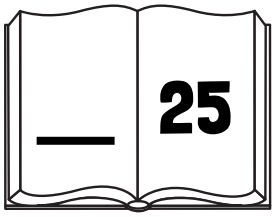

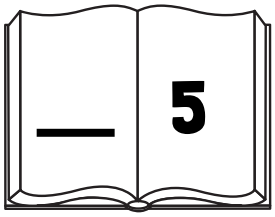

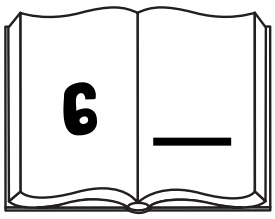

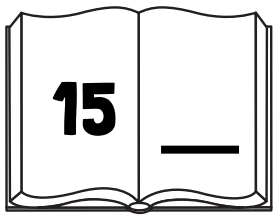

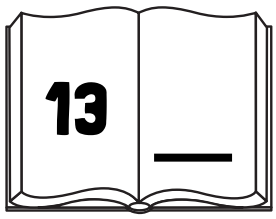

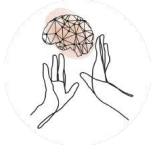

Autor pictogramas: Sergio Palao Procedencia: http://catedu.es/arasaac/ Licencia: CC (BY -NC) Autora: Mª Jesús Fernández. @a_traves_de_mis_sentidos. Canva Educación

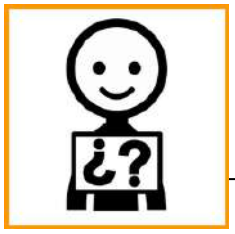

NOMBRE

Anterior/Posterior

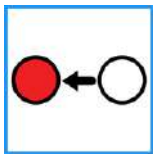

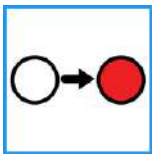

	1	
	5	
	9	

	12	
	16	
	9	

	10	
	17	
	8	

	31	
	18	
	20	

Autor pictogramas: Sergio Palao Procedencia: http://catedu.es/arasaac/ Licencia: CC (BY -NC) Autora: Mª Jesús Fernández. @a_traves_de_mis_sentidos. Canva Educación

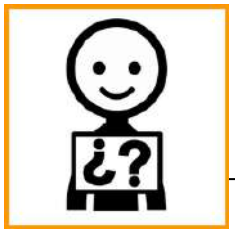

NOMBRE

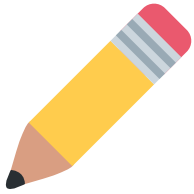

NÚMEROS HASTA EL 30

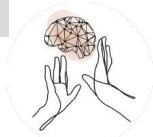

1				
		8		
				15
	17			
		23		
26			29	

Autor pictogramas: Sergio Palao Procedencia: http://catedu.es/arasaac/ Licencia: CC (BY -NC) Autora: Mª Jesús Fernández. @a_traves_de_mis_sentidos. Canva Educación

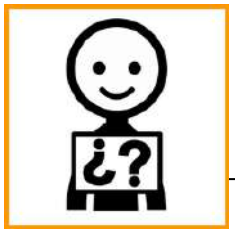

NOMBRE

NÚMEROS HASTA EL 30

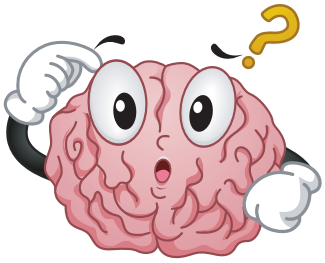

1		3	4	
6		8		

1		3	4	
6		8		

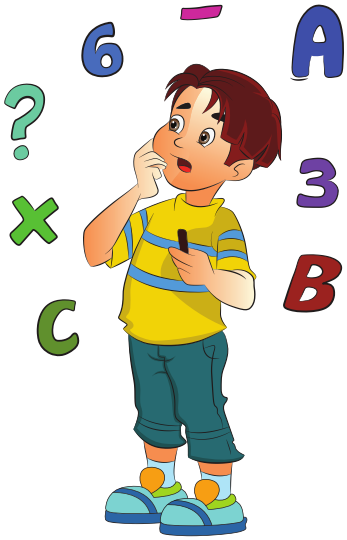

10			13	
		16		

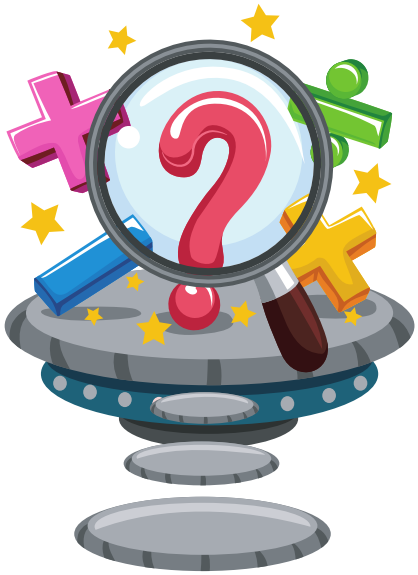

18			21	
		25		

21				25
				30

Autor pictogramas: Sergio Palao Procedencia: http://catedu.es/arasaac/ Licencia: CC (BY -NC) Autora: Mª Jesús Fernández. @a_traves_de_mis_sentidos. Canva Educación

COMPLETA LA SECUENCIA

INSTRUCCIONES: COMPLETA LAS SIGUIENTES SECUENCIAS ESCRIBIENDO LOS NÚMEROS QUE FALTAN.

1 — 3 — ___ — 7 — 9

2 — ___ — 6 — ___ — 10

5 — ___ — 15 — 20 — ___

16 — ___ — ___ — 19 — 25

___ — 22 — ___ — ___ — 25

___ — ___ — 28 — ___ — 30

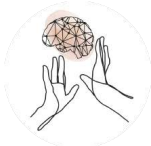

Autora: Mª Jesús Fernández. @a_traves_de_mis_sentidos. Canva Educación

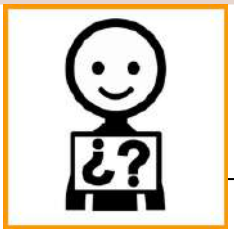

NOMBRE

Anterior/Posterior

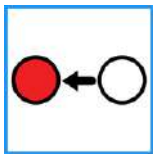

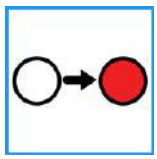

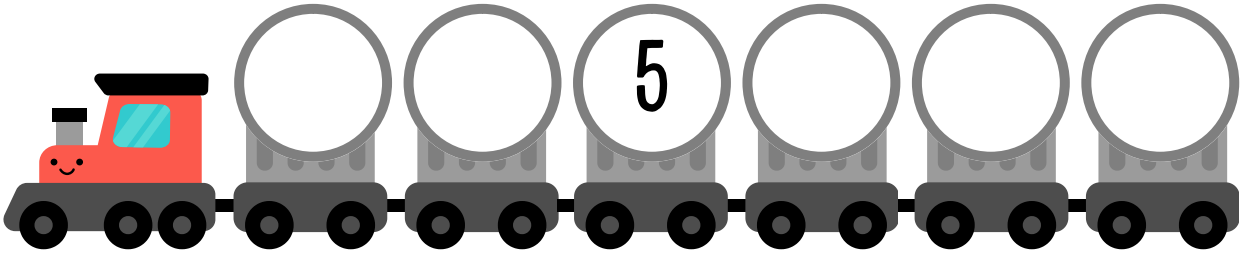

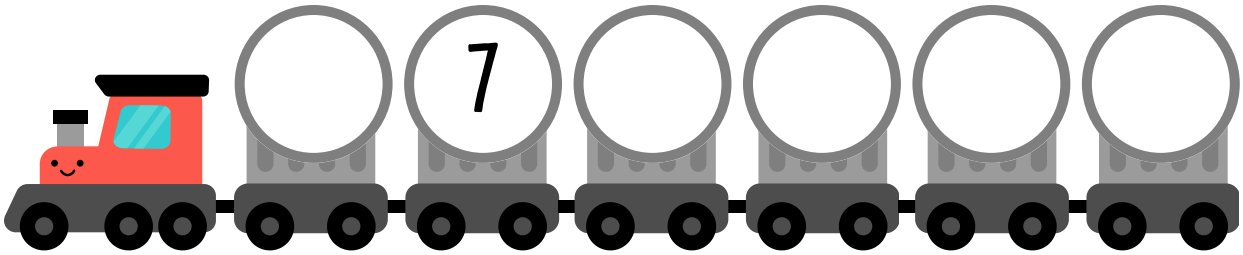

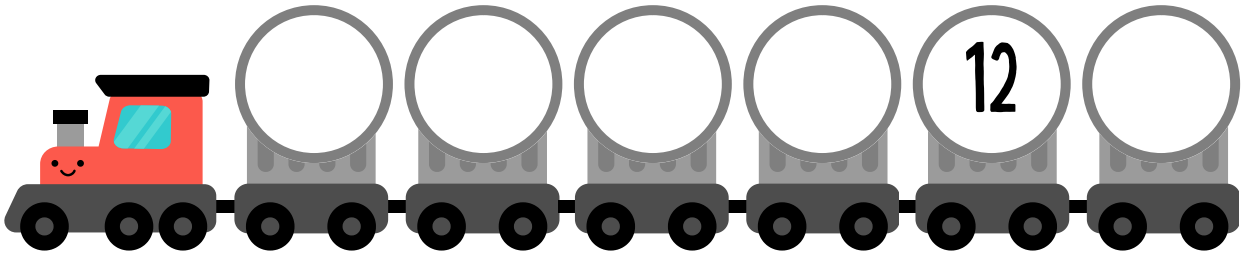

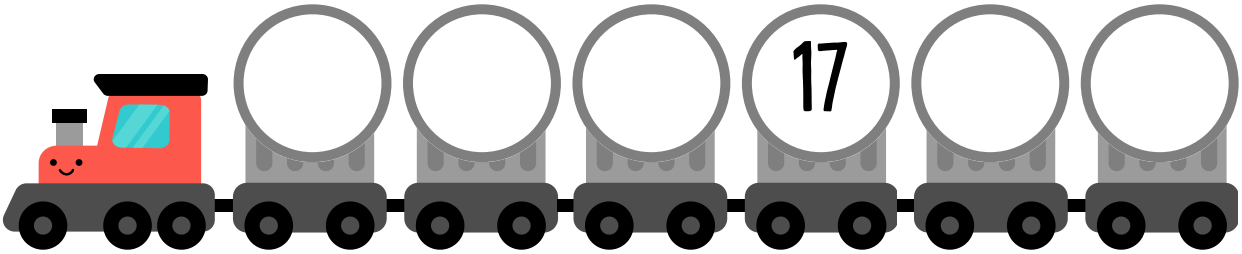

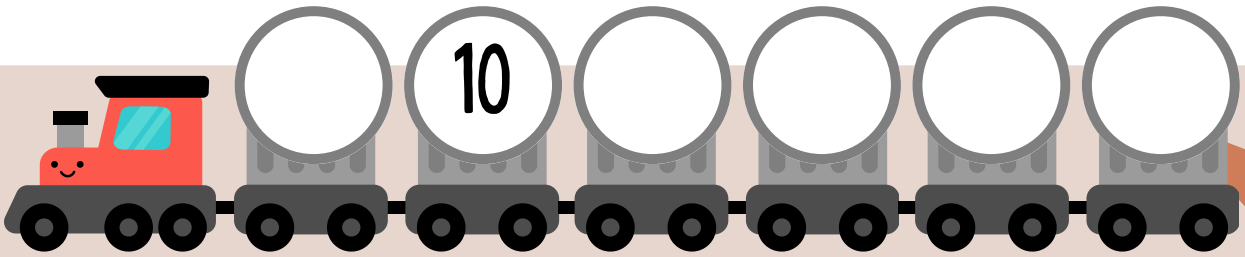

Autor pictogramas: Sergio Palao Procedencia: http://catedu.es/arasaac/ Licencia: CC (BY -NC) Autora: Mª Jesús Fernández. @a_traves_de_mis_sentidos. Canva Educación

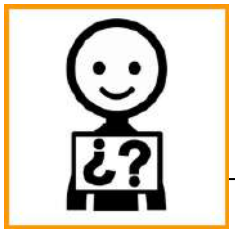

NOMBRE

Anterior/Posterior

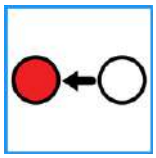

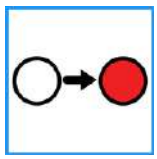

COMPLETA

1		3		5
	7		9	
11		13		15
	17		19	

Autor pictogramas: Sergio Palao Procedencia: http://catedu.es/arasaac/ Licencia: CC (BY -NC) Autora: Mª Jesús Fernández. @a_traves_de_mis_sentidos. Canva Educación

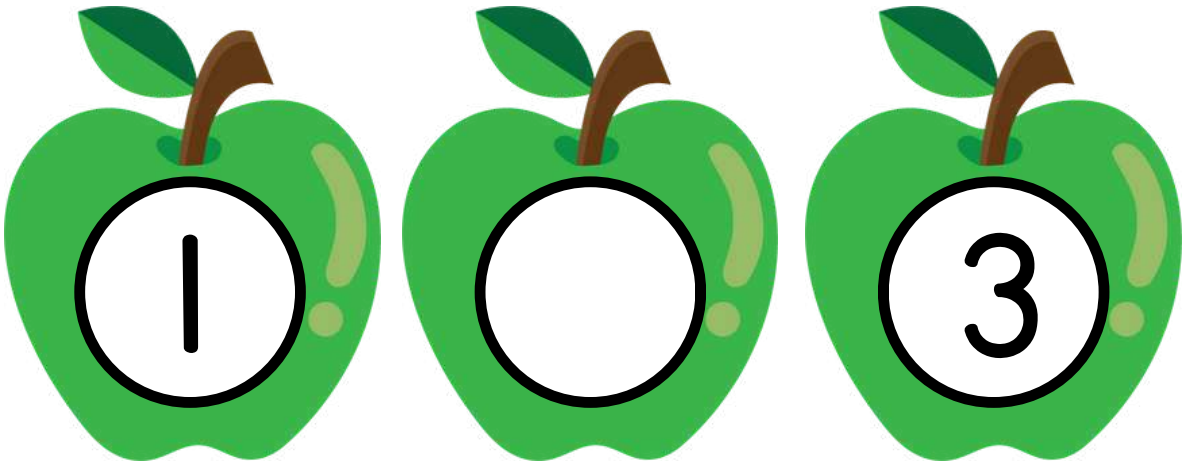

2	4	5

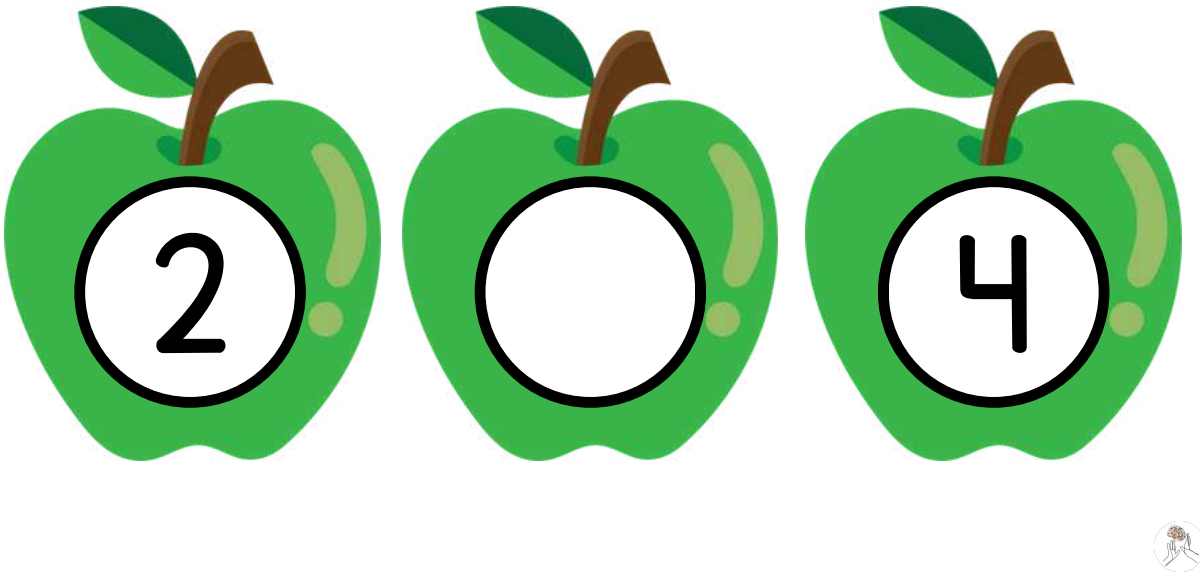

1	6	3

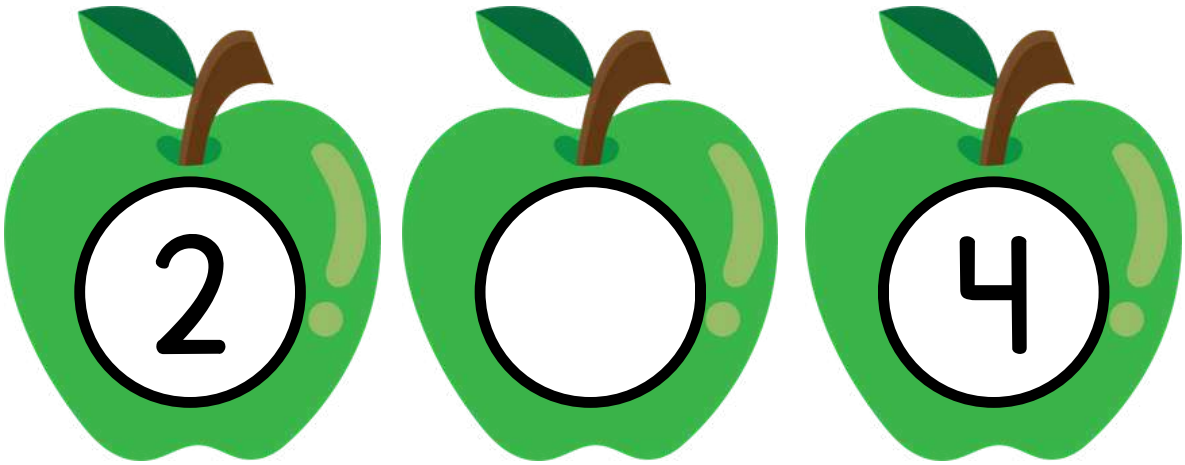

1	5	3

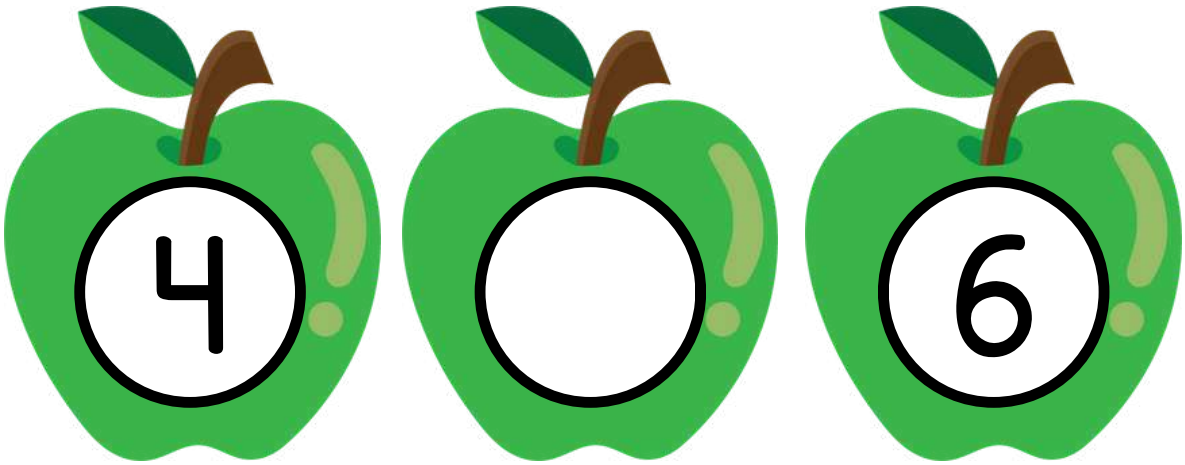

5	2	7

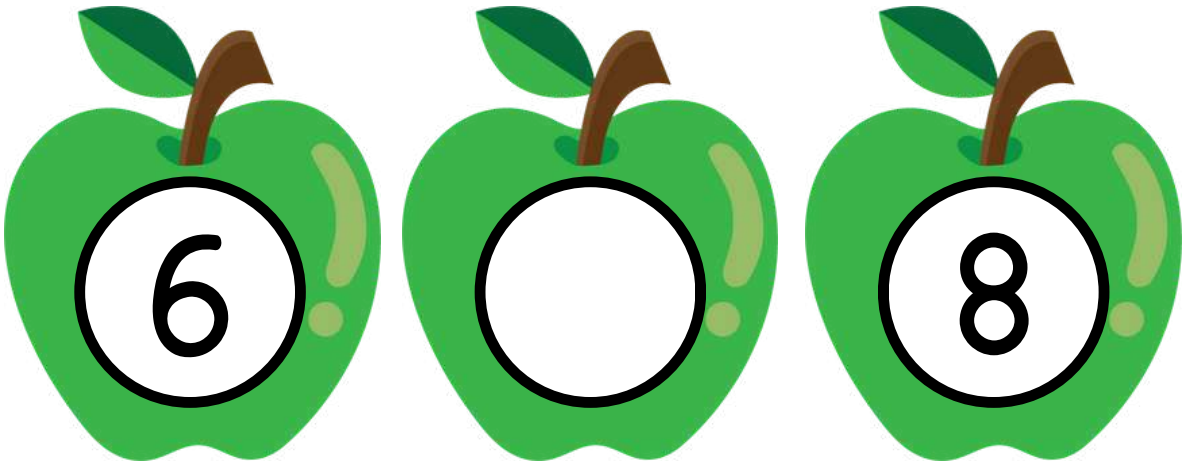

7	5	9

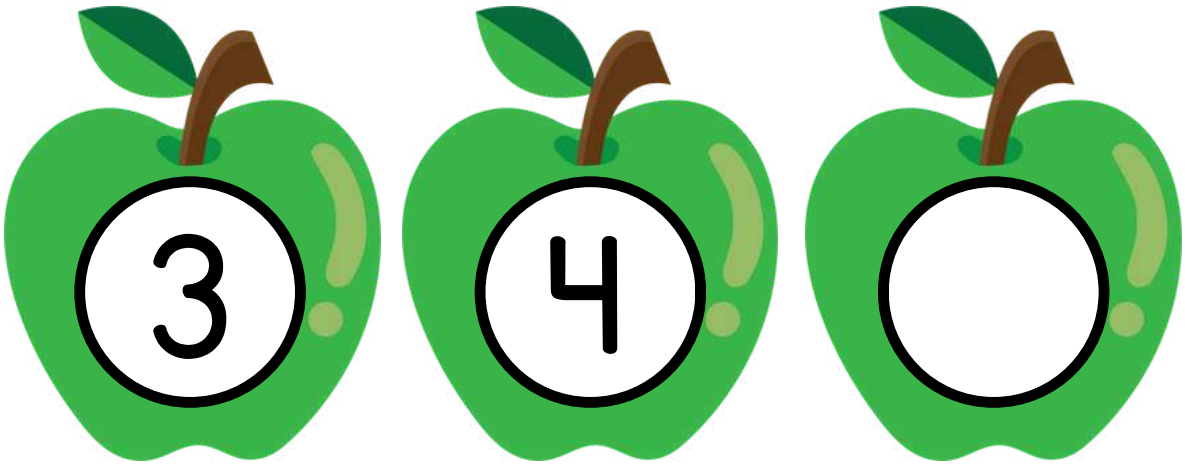

7	6	5

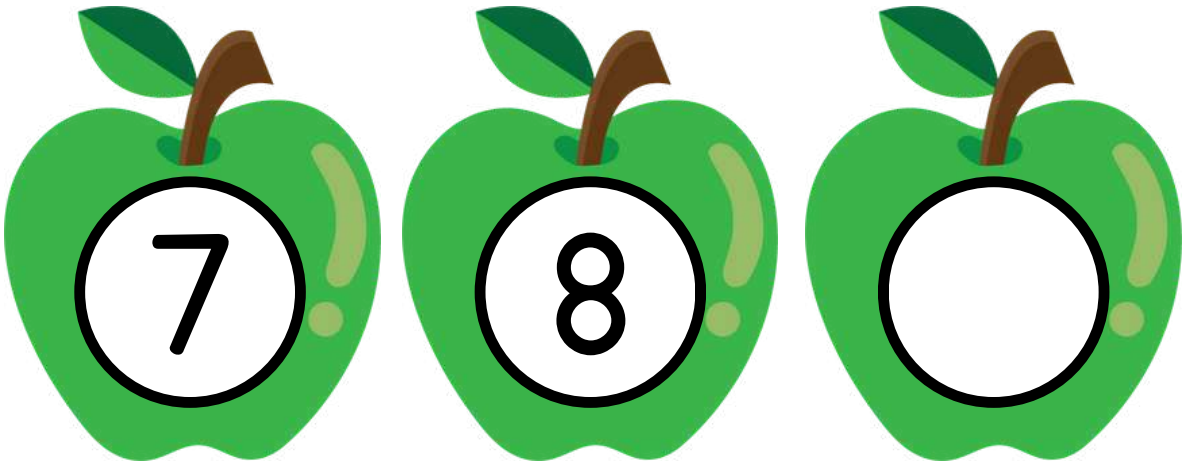

10	9	6

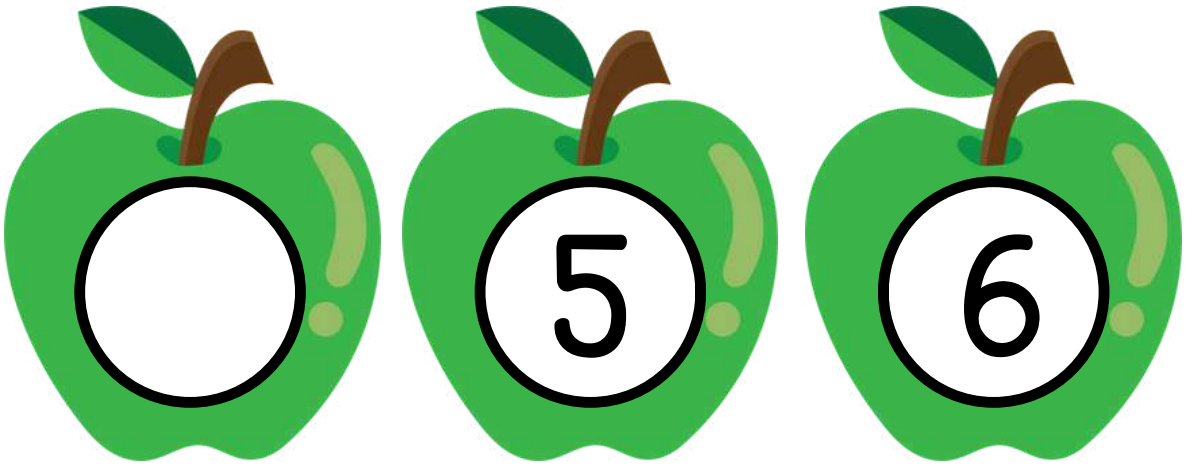

3	2	4

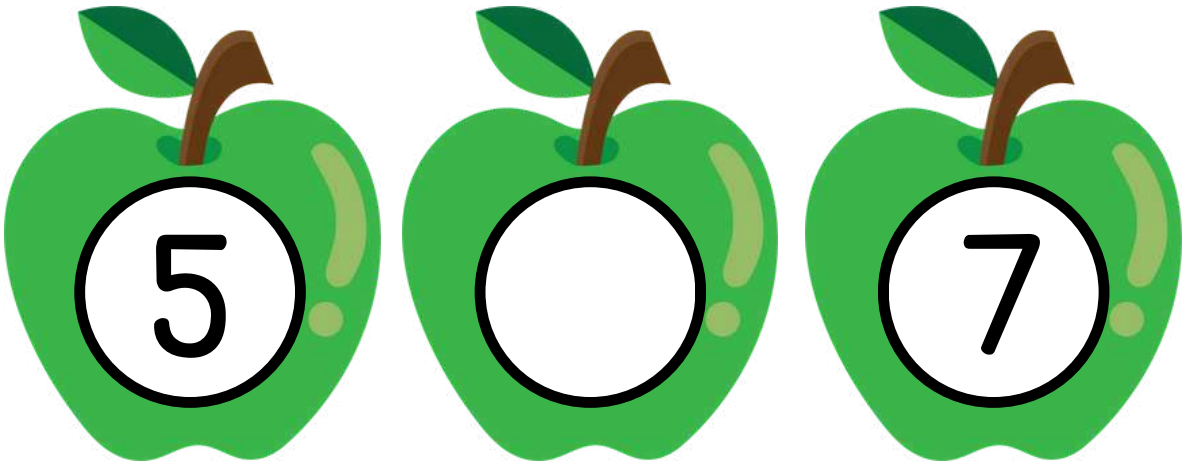

3	6	9

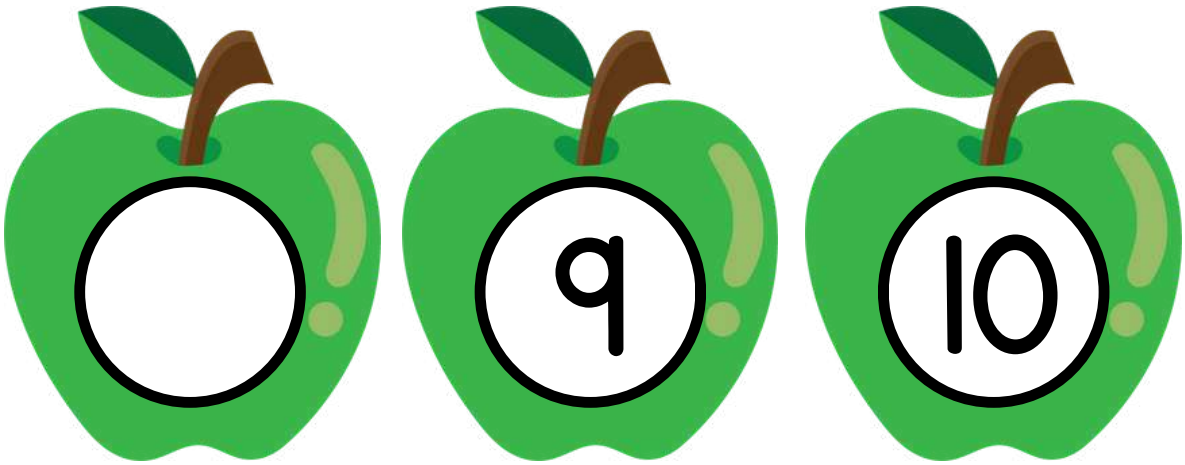

7	6	8

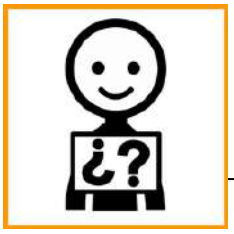

NOMBRE

Anterior/Posterior

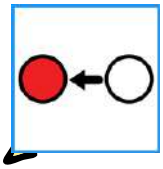

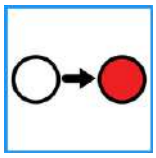

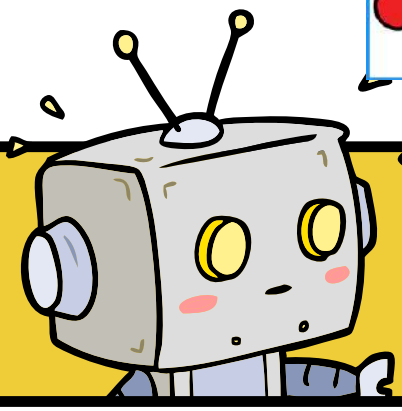

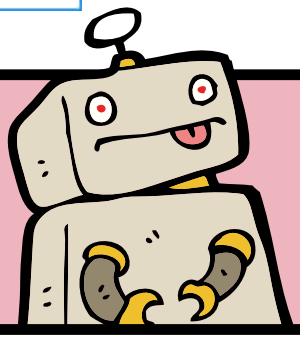

ANTERIOR	
	6
	3
	8
	9
	5
	10
	2

POSTERIOR	
11	
18	
14	
20	
19	
15	
13	

Autor pictogramas: Sergio Palao Procedencia: http://catedu.es/arasaac/ Licencia: CC (BY -NC) Autora: Mª Jesús Fernández. @a_traves_de_mis_sentidos. Canva Educación

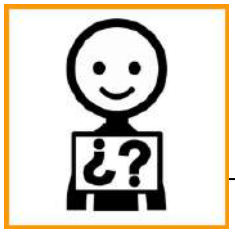

NOMBRE

Anterior/Posterior

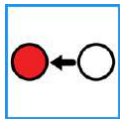

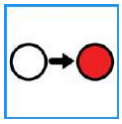

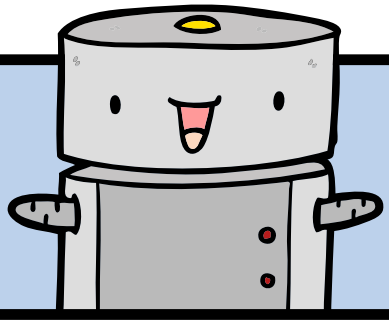

ANTERIOR

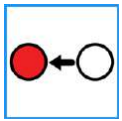

	23
	20
	29
	25
	21
	26
	24

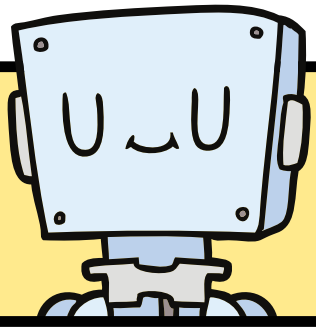

POSTERIOR

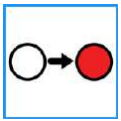

29	
21	
31	
23	
30	
24	
30	

Autor pictogramas: Sergio Palao Procedencia: http://catedu.es/arasaac/ Licencia: CC (BY -NC) Autora: Mª Jesús Fernández. @a_traves_de_mis_sentidos. Canva Educación

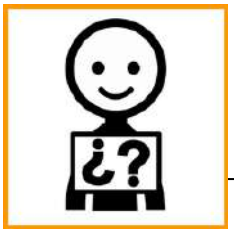

NOMBRE

Anterior/Posterior

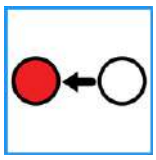

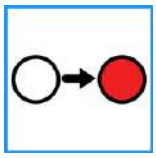

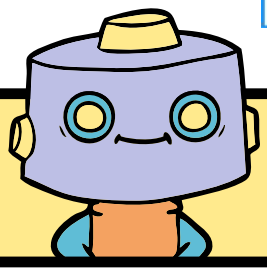

ANTERIOR	POSTERIOR

	3	
	8	
	1	
	6	
	9	
	2	
	5	
	7	

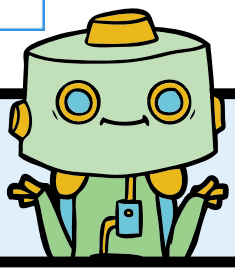

ANTERIOR	POSTERIOR

	17	
	19	
	11	
	14	
	12	
	16	
	15	
	18	

Autor pictogramas: Sergio Palao Procedencia: http://catedu.es/arasaac/ Licencia: CC (BY -NC) Autora: Mª Jesús Fernández. @a_traves_de_mis_sentidos. Canva Educación

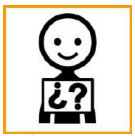

NOMBRE _____

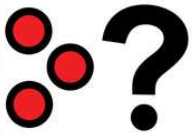

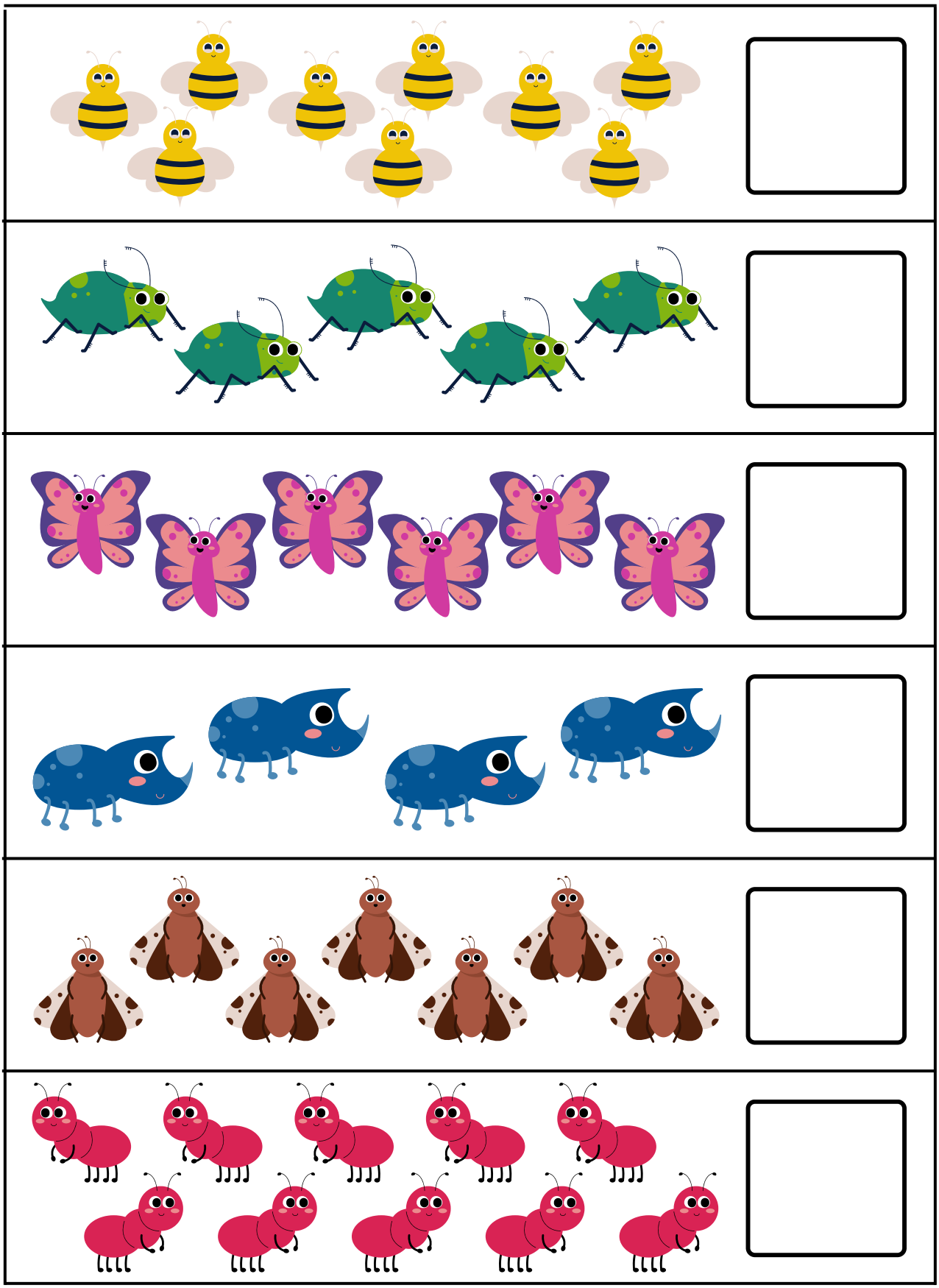

CUÁNTOS HAY

Autor pictogramas: Sergio Palao Procedencia: http://catedu.es/arasaac/ Licencia: CC (BY -NC) Autora: Mª Jesús Fernández. @a_traves_de_mis_sentidos. Canva Educación

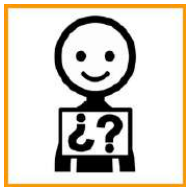

NOMBRE _____

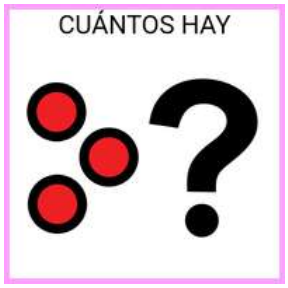

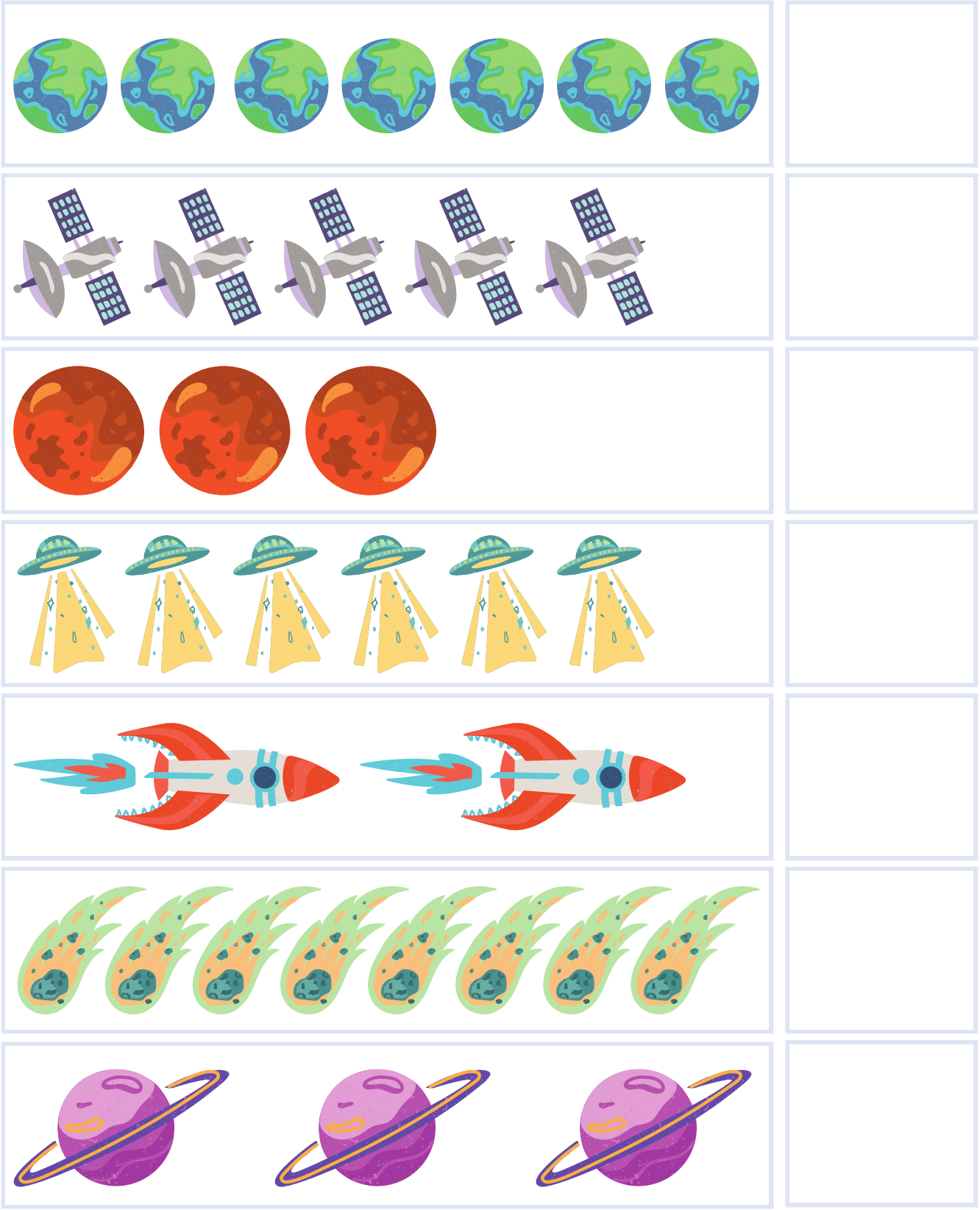

CUÁNTOS HAY

Autor pictogramas: Sergio Palao Procedencia: http://catedu.es/arasaac/ Licencia: CC (BY -NC) Autora: Mª Jesús Fernández. @a_traves_de_mis_sentidos. Canva Educación

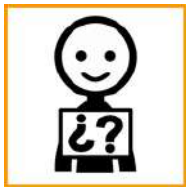

NOMBRE _____

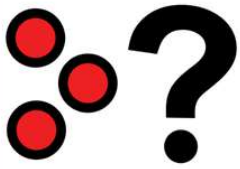

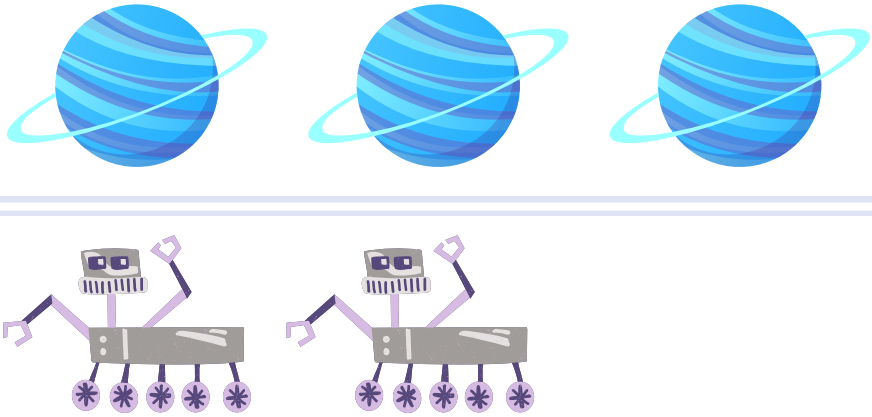

CUÁNTOS HAY

Autor pictogramas: Sergio Palao Procedencia: http://catedu.es/arasaac/ Licencia: CC (BY -NC) Autora: Mª Jesús Fernández. @a_traves_de_mis_sentidos. Canva Educación

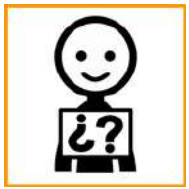

NOMBRE _____

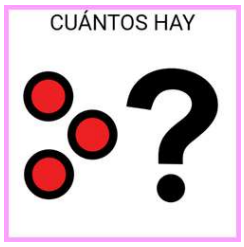

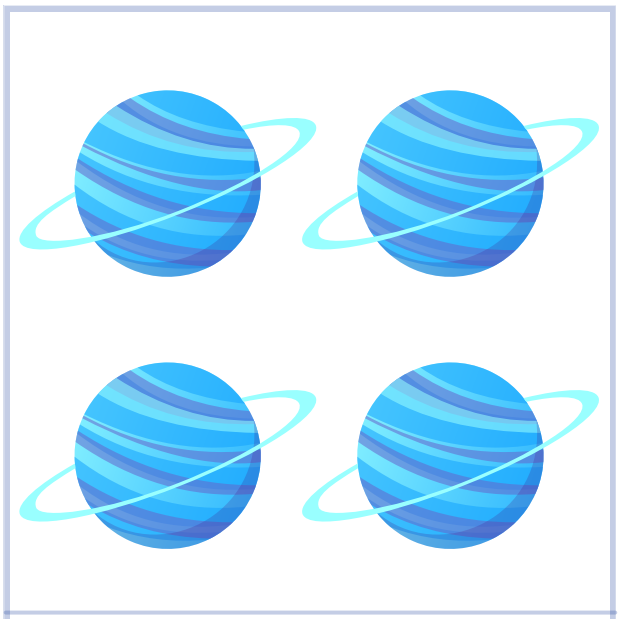

4 1 3 2

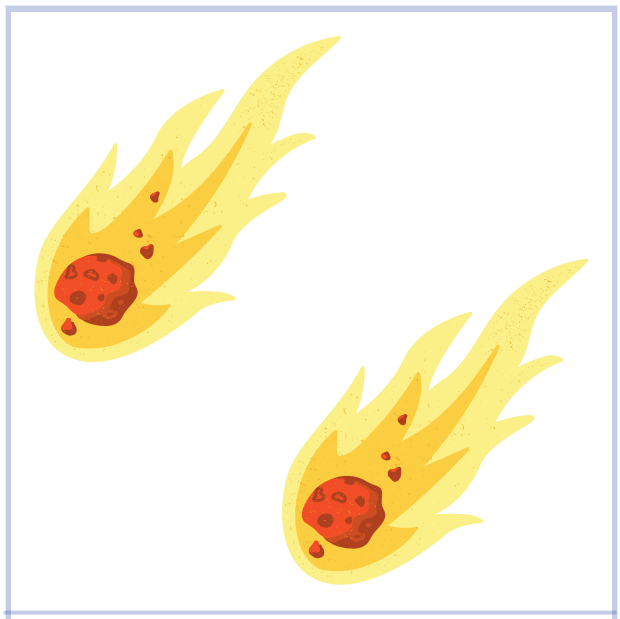

2 3 5 7

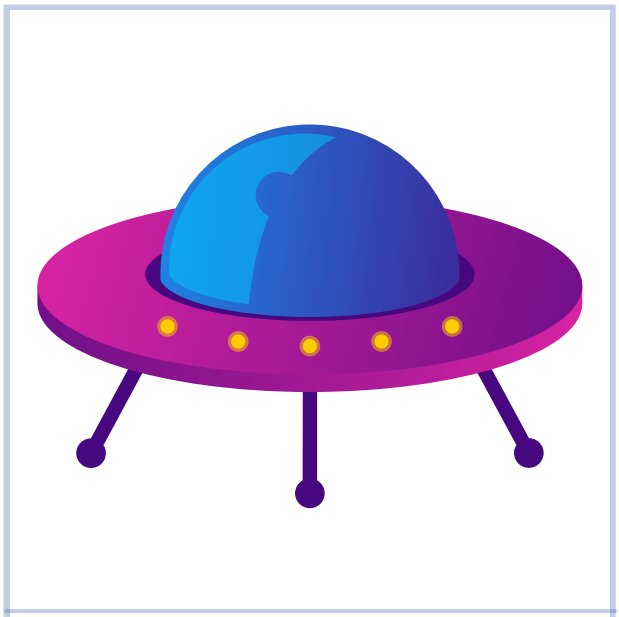

2 1 5 4

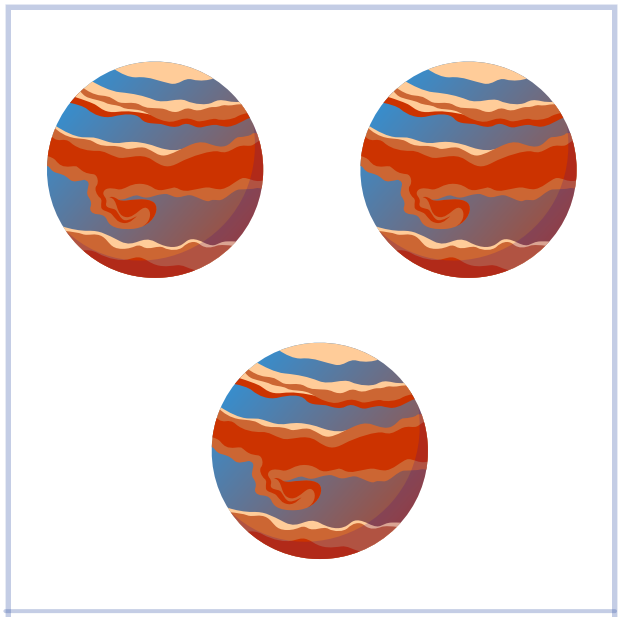

8 7 4 3

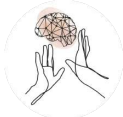

Autor pictogramas: Sergio Palao Procedencia: http://catedu.es/arasaac/ Licencia: CC (BY -NC) Autora: Mª Jesús Fernández. @a_traves_de_mis_sentidos. Canva Educación

NOMBRE

CUÁNTOS HAY

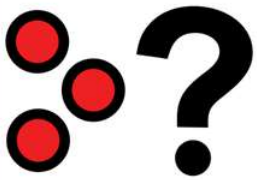

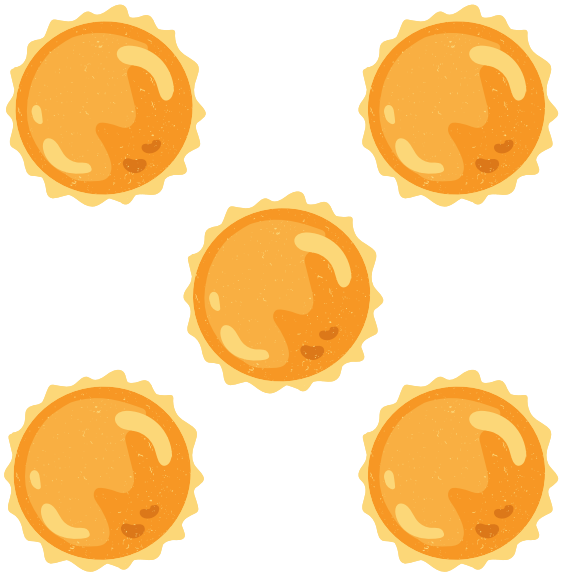

5 4 6 9

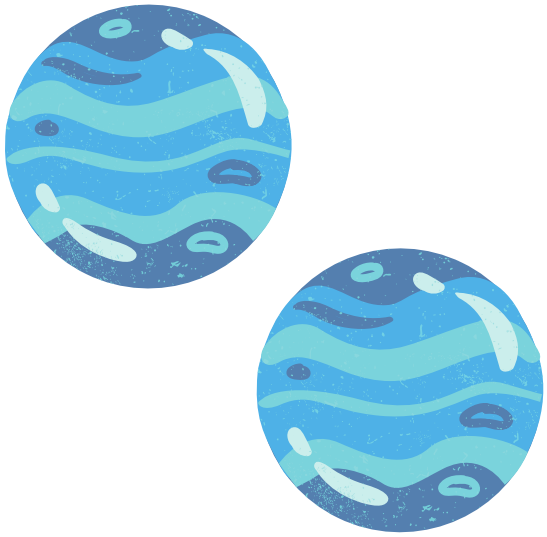

1 2 3 4

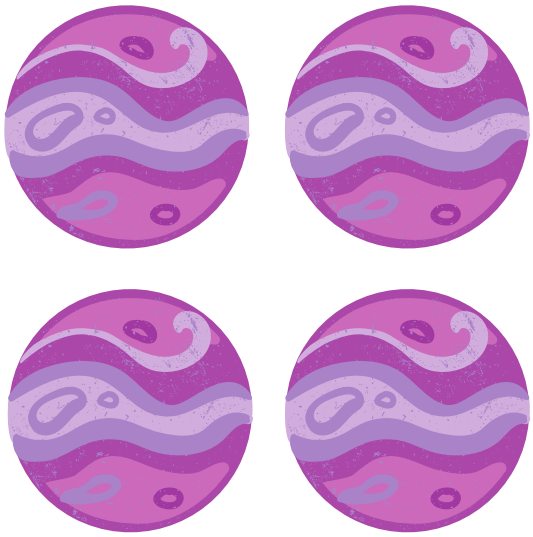

7 5 6 4

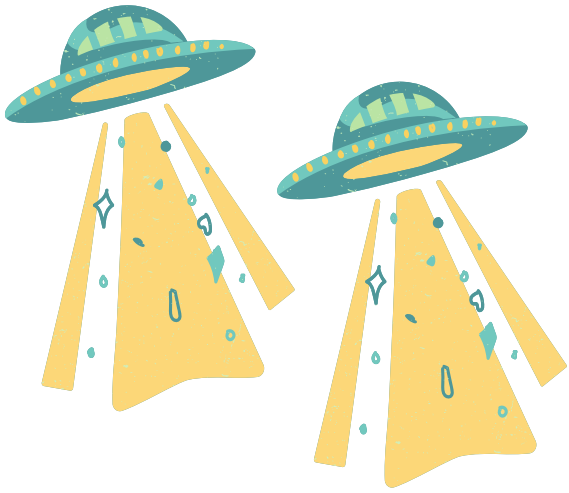

3 2 5 6

Autor pictogramas: Sergio Palao Procedencia: http://catedu.es/arasaac/ Licencia: CC (BY -NC) Autora: Mª Jesús Fernández. @a_traves_de_mis_sentidos. Canva Educación

NOMBRE

CUÁNTOS HAY

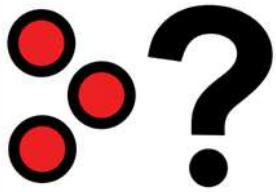

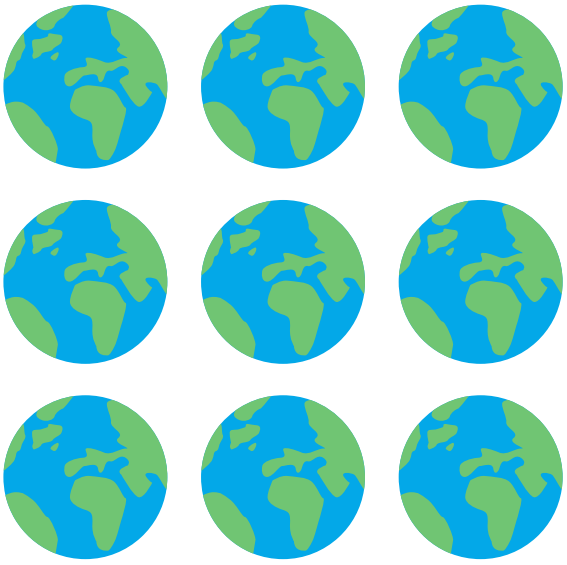

5 9 2 1

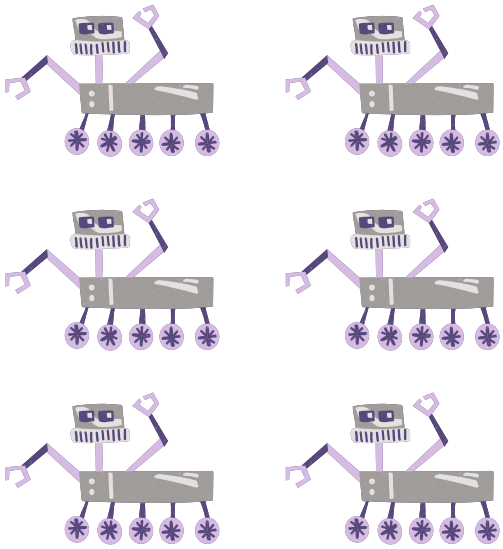

1 3 6 5

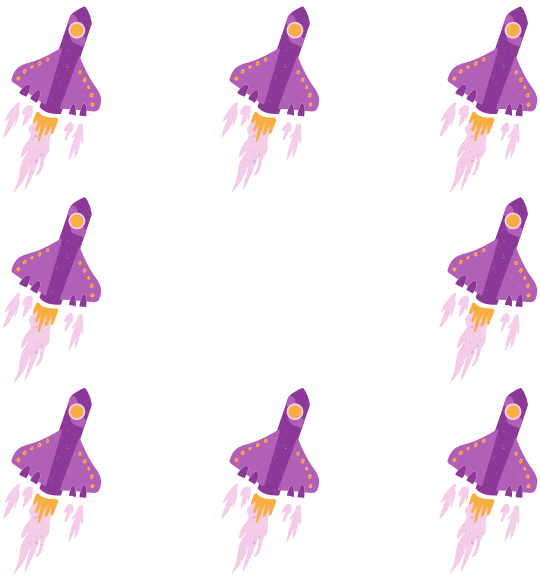

7 8 9 6

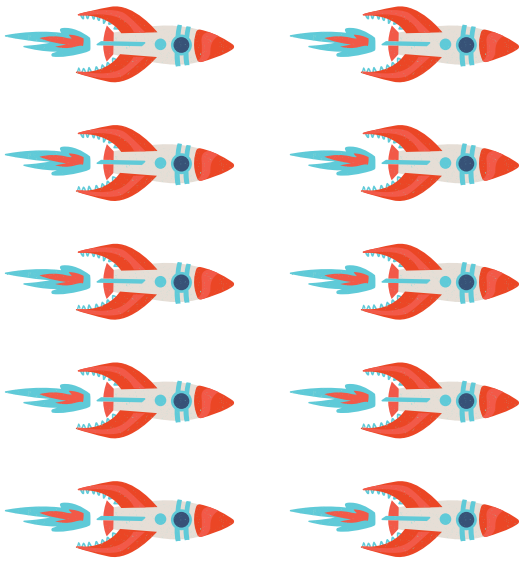

10 5 6 8

Autor pictogramas: Sergio Palao Procedencia: http://catedu.es/arasaac/ Licencia: CC (BY -NC) Autora: Mª Jesús Fernández. @a_traves_de_mis_sentidos. Canva Educación

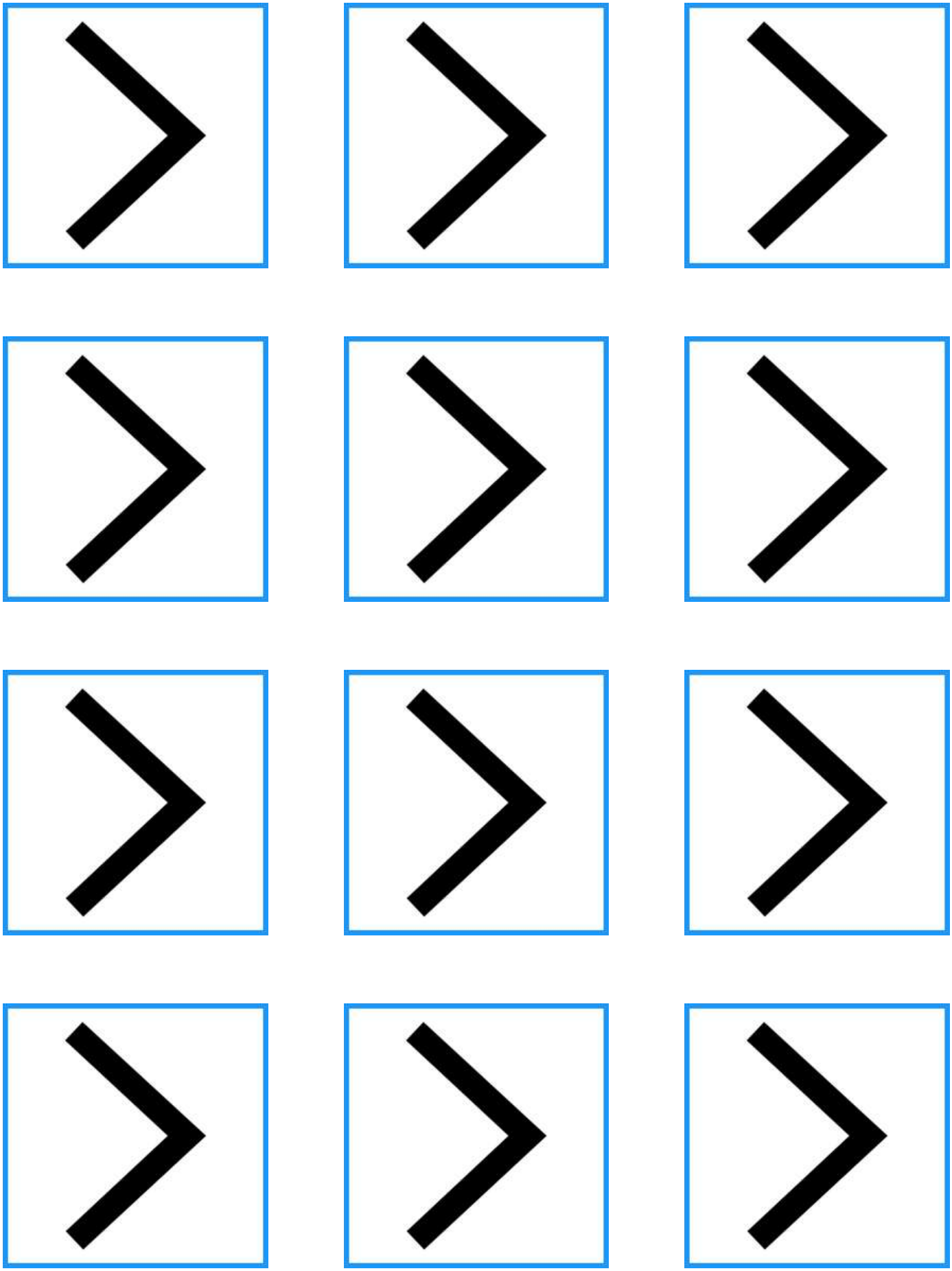

Autor pictogramas: Sergio Palao Procedencia: http://catedu.es/arasaac/ Licencia: CC (BY -NC) Autora: Mª Jesús Fernández. @a_traves_de_mis_sentidos. Canva Educación

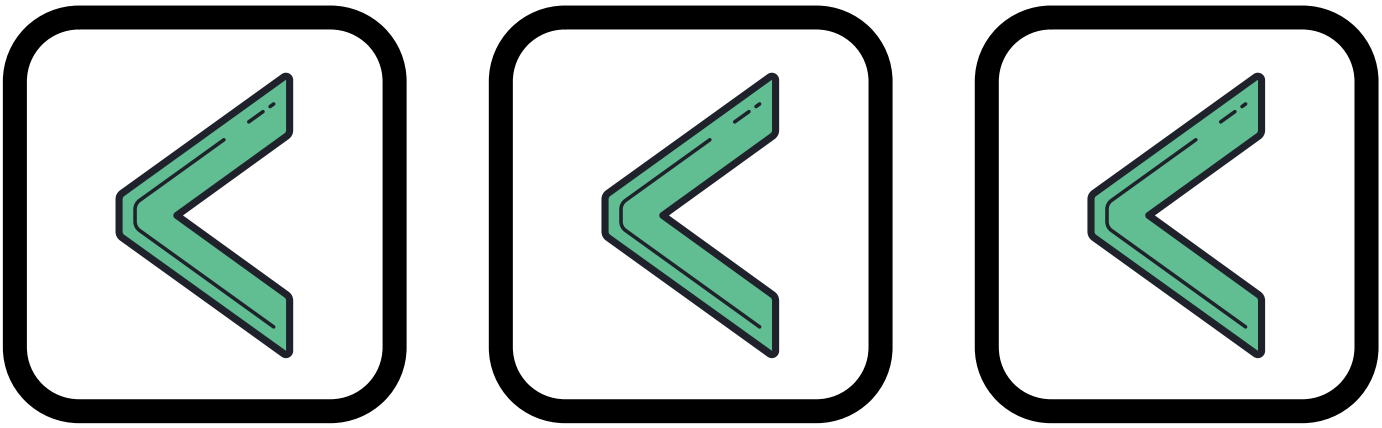

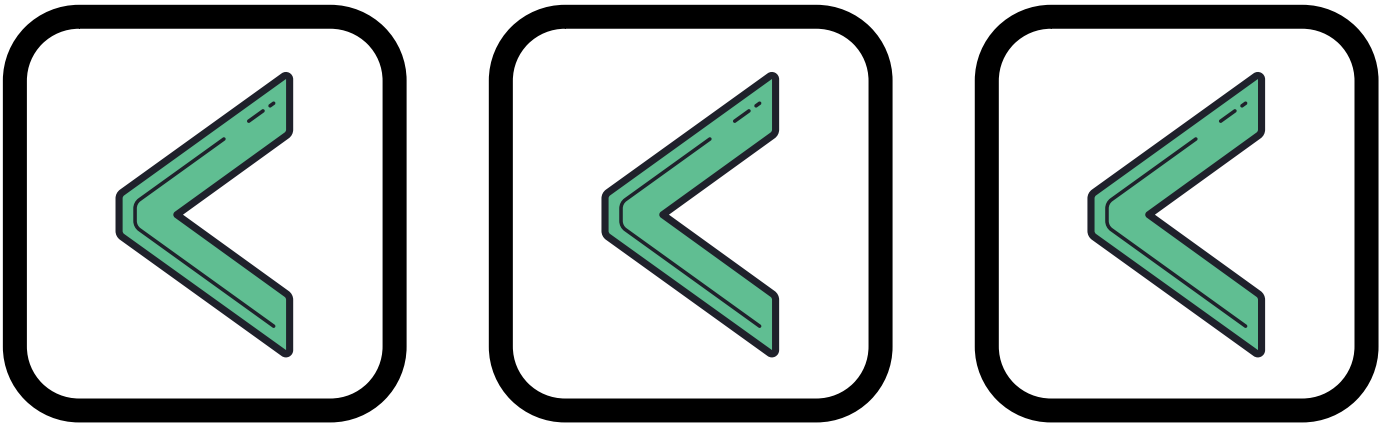

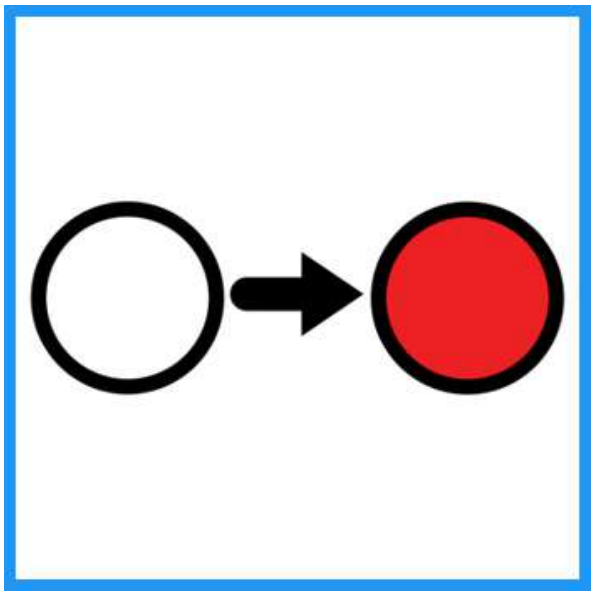

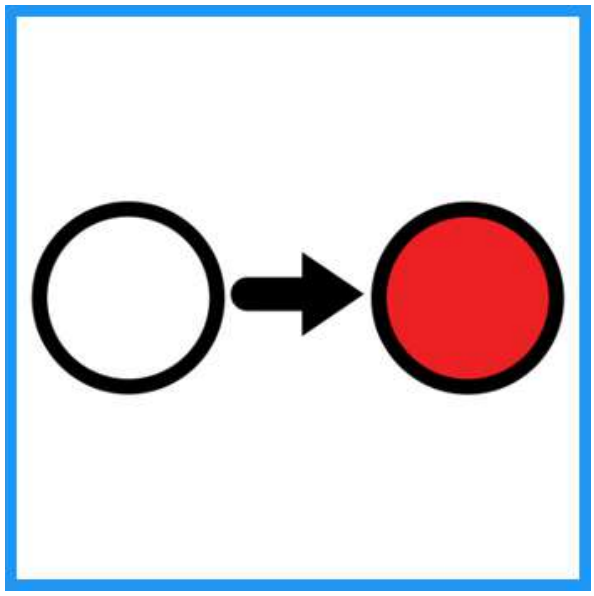

Autor pictogramas: Sergio Palao Procedencia: http://catedu.es/arasaac/ Licencia: CC (BY -NC) Autora: Mª Jesús Fernández. @a_traves_de_mis_sentidos. Canva Educación

0 7 9

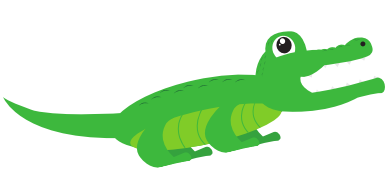

PLANTILLA

MAYOR-MENOR-IGUAL

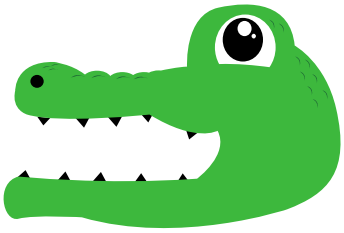

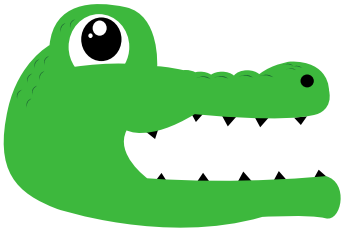

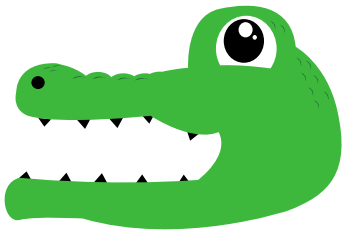

Autora: Mª Jesús Fernández. @a_traves_de_mis_sentidos. Canva Educación

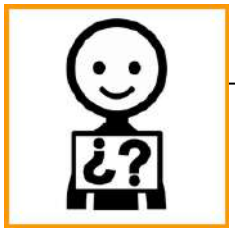

NOMBRE

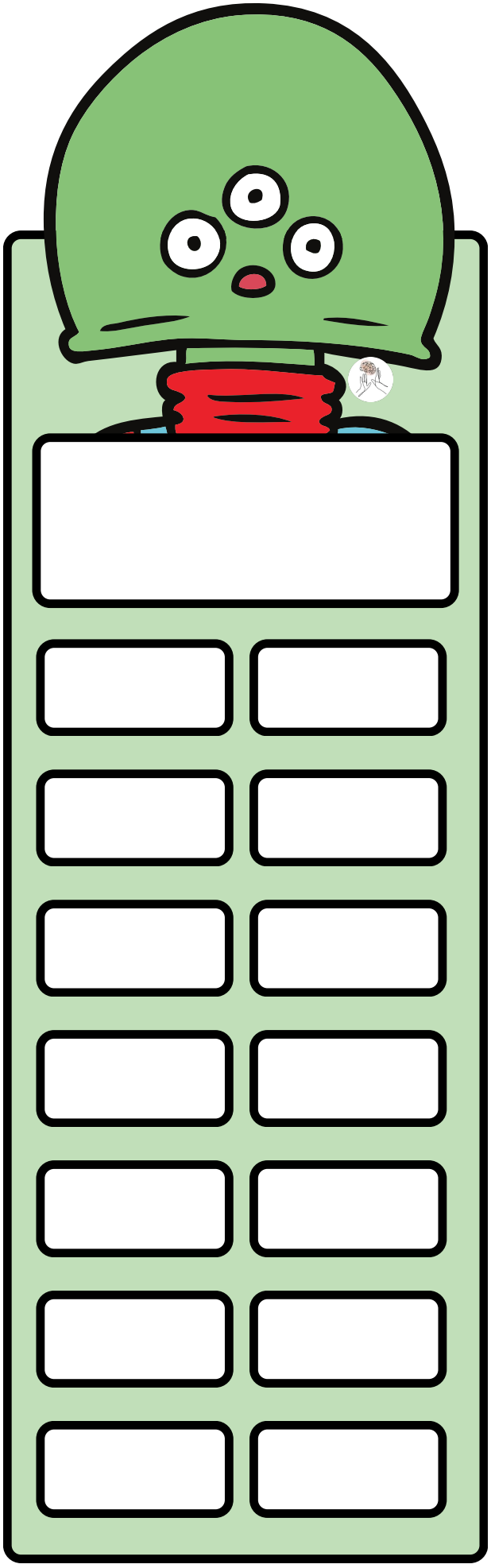

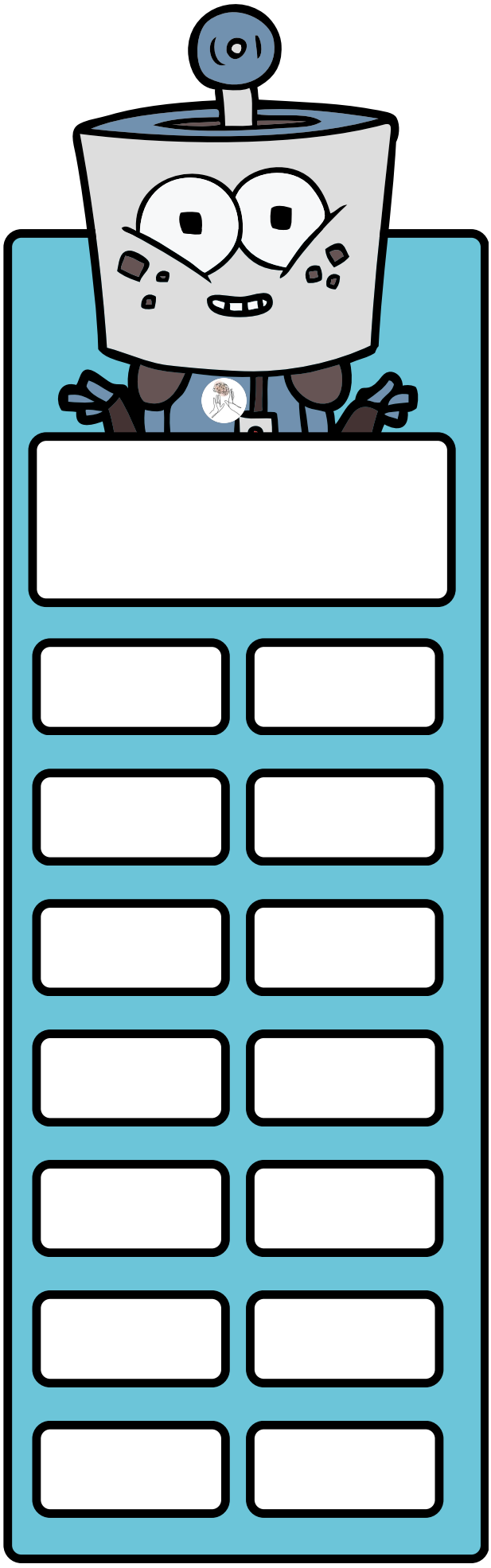

Autora: Mª Jesús Fernández. @a_traves_de_mis_sentidos. Canva Educación